Family of Living Things

Name _____

Scientists divide living things into five main groups called kingdoms. Complete the chart comparing the five kingdoms.

	Kingdoms				
	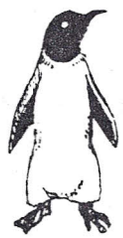 Animal	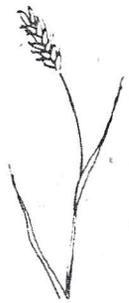 Plant	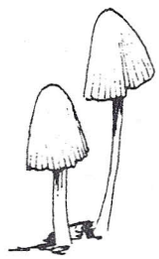 Fungus	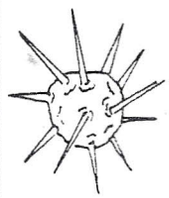 Protist	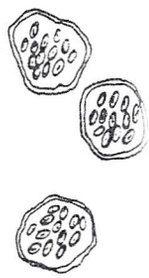 Moneran
Does it make food? (Yes; No; Yes/No)					
Does it move about? (Yes; No; Some)					
How many cells does it have? (One; Many)					
Does the cell have a nucleus? (Yes; No)					
Examples					

© 1990 Instructional Fair, Inc